NAME _____ DATE _____

FINDING VALUES ON METER STRIPS

Each unit length on both number lines is 10 centimeters.
(Note: Number lines not drawn to scale).

1. a)

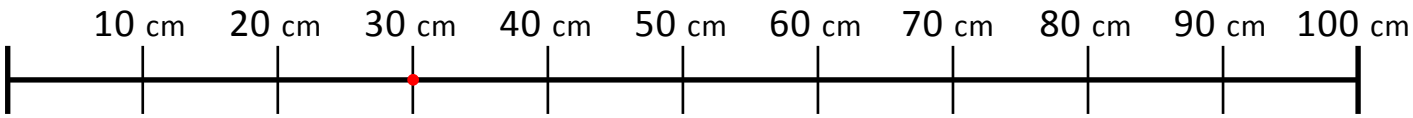

Show 30 centimeters more than 65 centimeters on the number line.

Each unit is the length of 10 centimeters.

30 centimeters more than 65 centimeters.

= ____ + 65.

60 5

= 30 + 60 + __ = 90 + 5 = ___.

b)

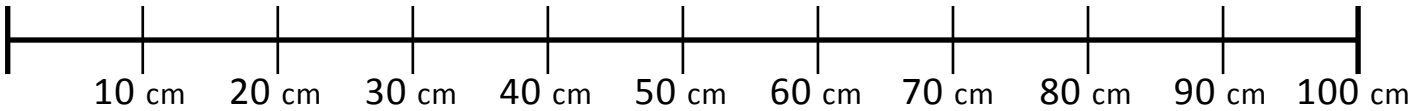

Show 20 centimeters more than 75 centimeters on the number line.

20 centimeters more than 75 centimeters.

= ___ + 75.

70 5

= 20 + ___ + 5 = ___ + 5 = 95.

Each unit is the length of 10 centimeters.

c) Write an addition sentence to math each number line.

30 + 65 = ___ and 20 + 75 = ___.

edubuzzkids.com © 2015. All Rights Reserved.